Read, Write and Compare the Time: 12-Hour and 24-Hour

Read the time on these analogue clocks. Write each time in 12-hour and 24-hour formats.

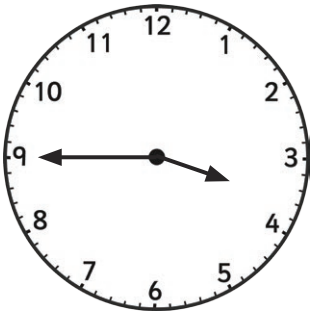

In the morning

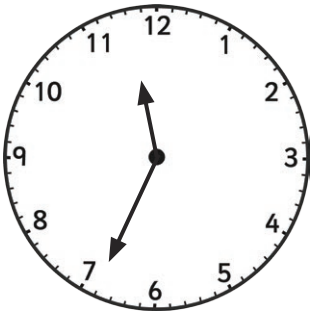

In the evening

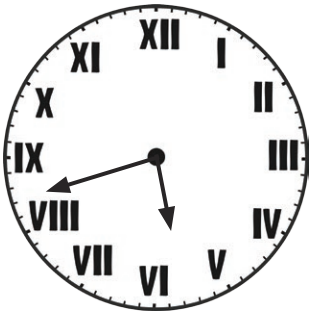

In the afternoon

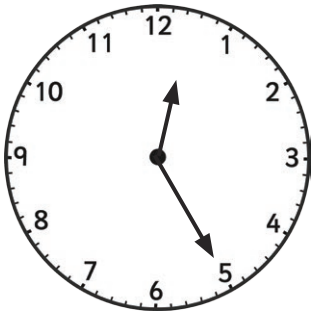

In the early morning

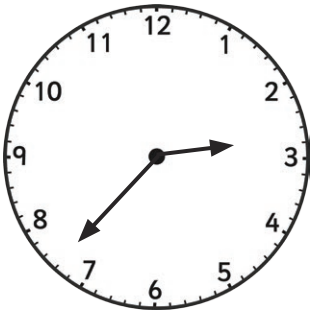

In the afternoon

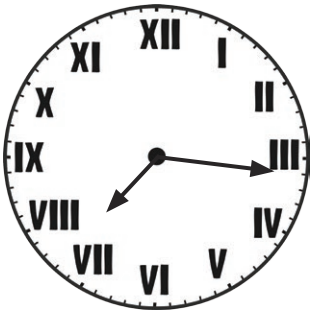

In the morning

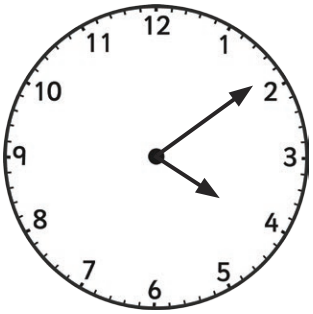

In the morning

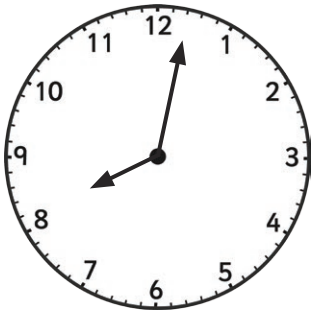

In the evening

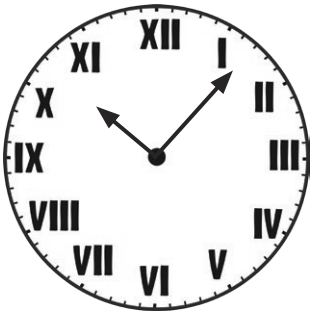

In the morning

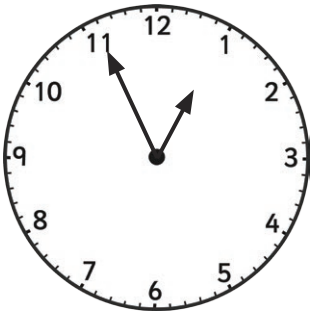

In the afternoon

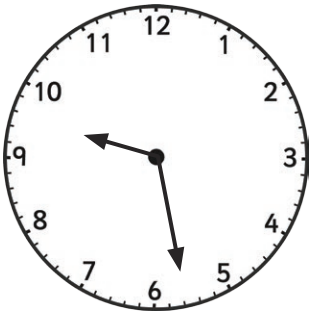

In the evening

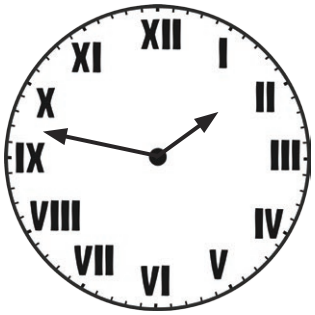

In the afternoon

visit twinkl.com

Read, Write and Compare the Time: Match Analogue to Digital

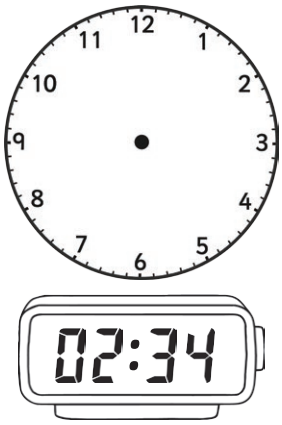

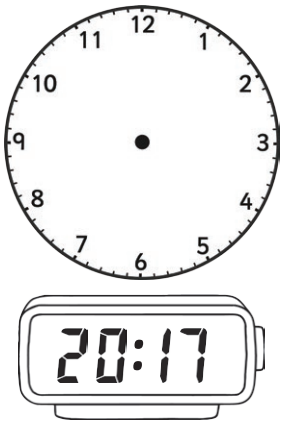

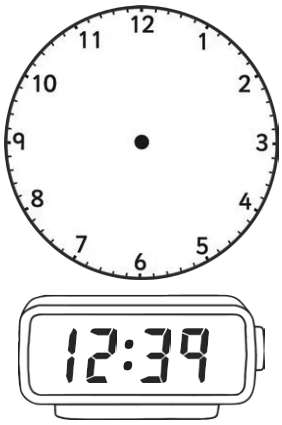

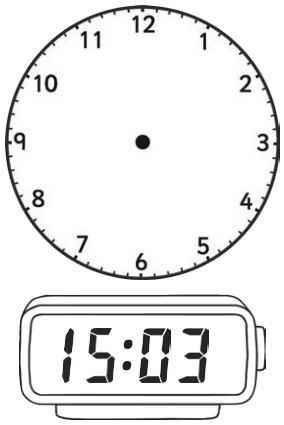

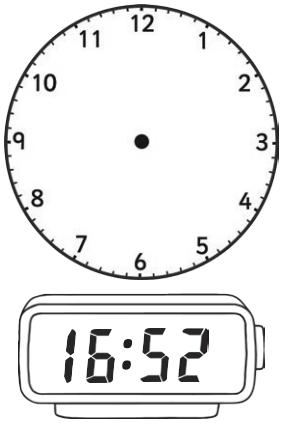

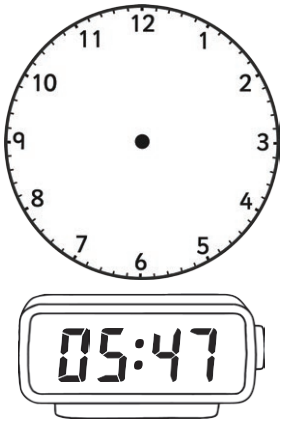

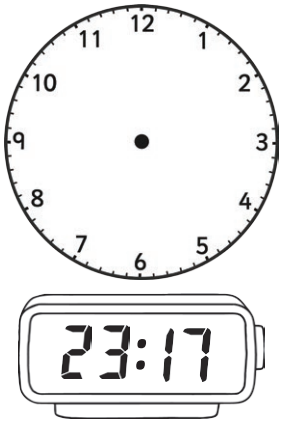

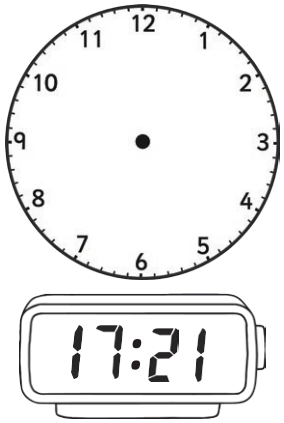

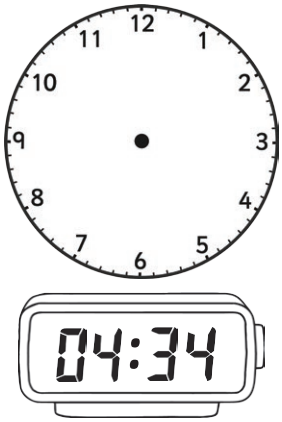

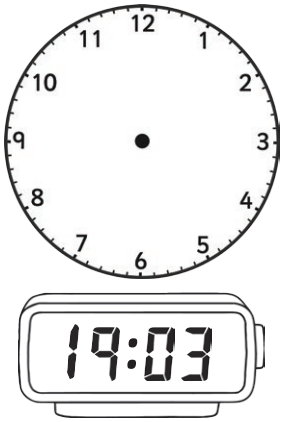

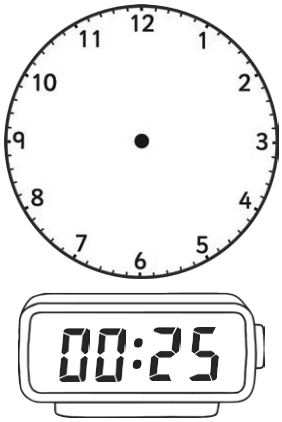

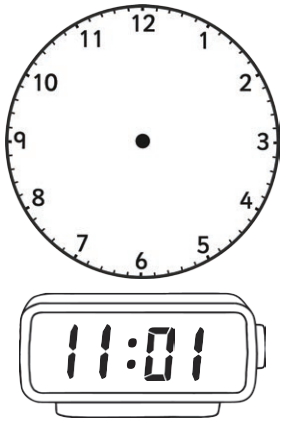

Draw the time on each clock to match the digital time.

visit twinkl.com

Compare the Time: Which Is Earlier?

For each pair of clocks, ring the earlier time.

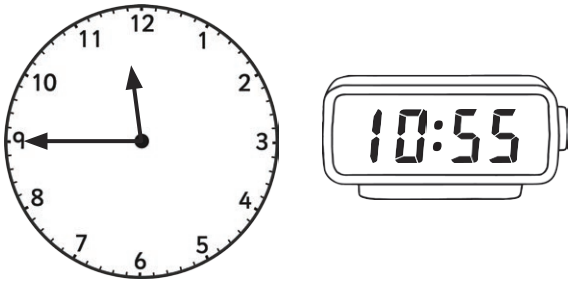

(morning)

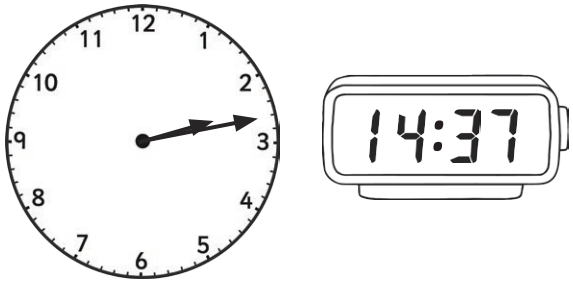

(afternoon)

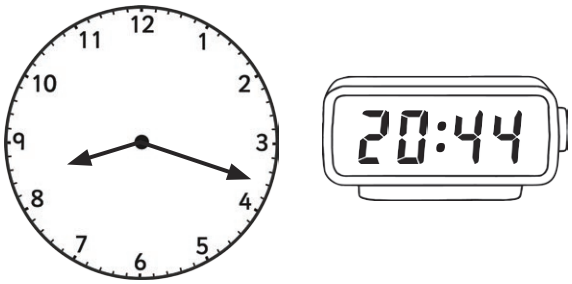

(evening)

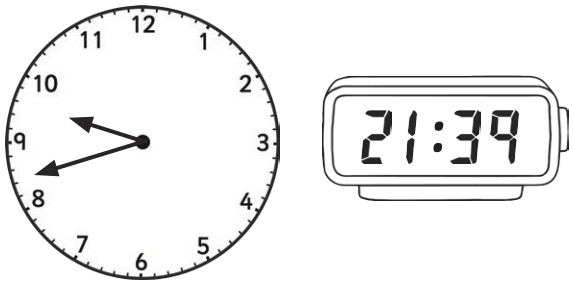

(evening)

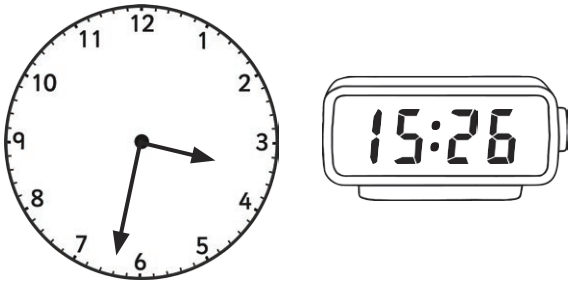

(afternoon)

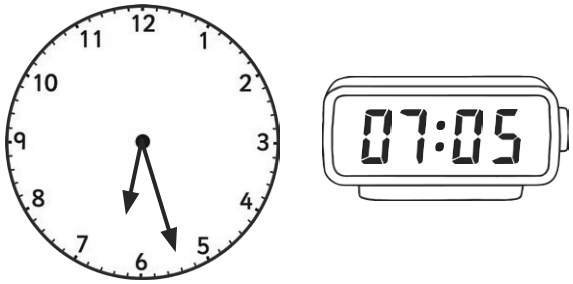

(morning)

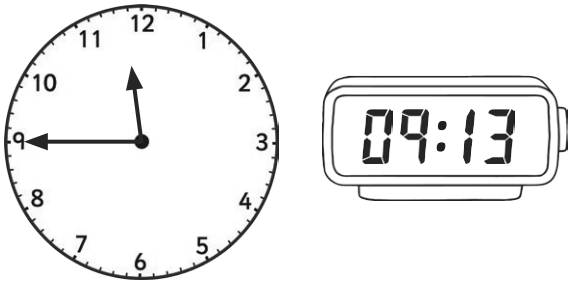

(morning)

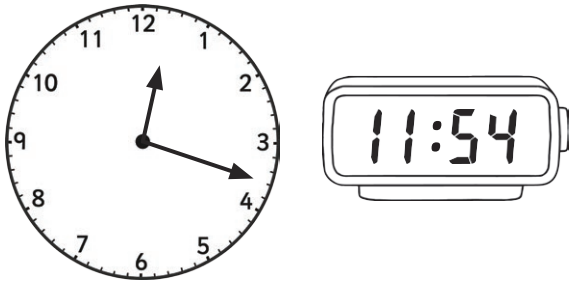

(afternoon)

visit twinkl.com

Read, Write and Compare the Time: 12-Hour and 24-Hour Answers

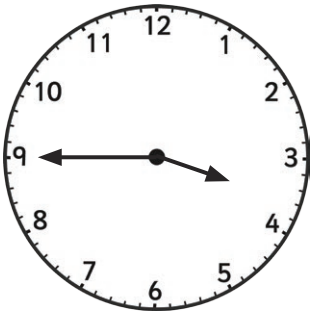

Read the time on these analogue clocks. Write each time in 12-hour and 24-hour formats.

In the morning
3:45 a.m.
03:45

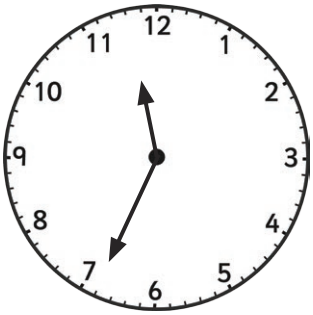

In the evening
11:34 p.m.
23:34

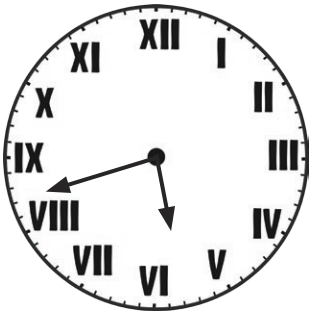

In the afternoon
5:42 p.m.
17:42

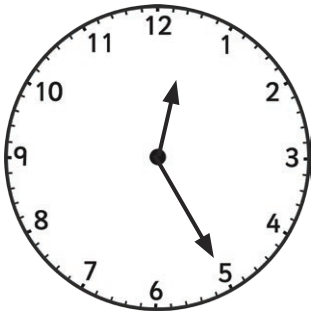

In the early morning
12:25 a.m.
00:25

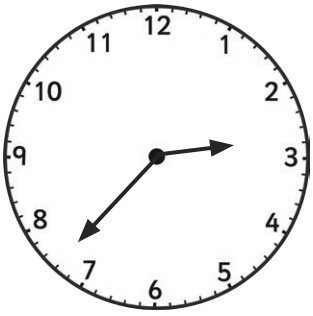

In the afternoon
2:37 p.m.
14:37

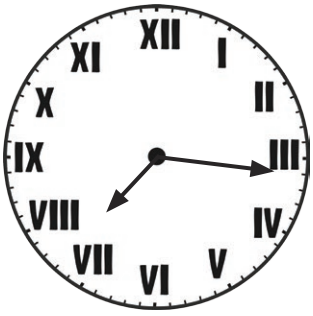

In the morning
7:16 a.m.
07:16

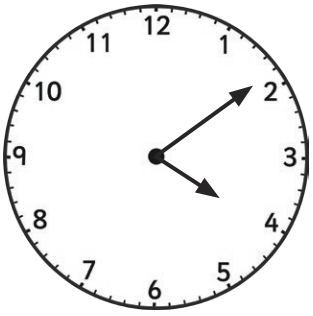

In the morning
4:09 a.m.
04:09

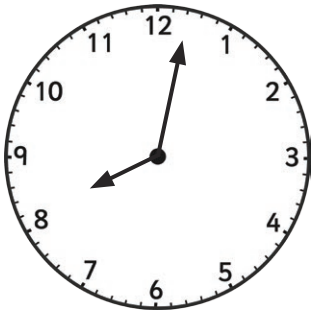

In the evening
8:02 p.m.
20:02

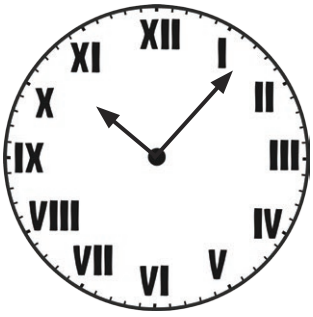

In the morning
10:07 a.m.
10:07

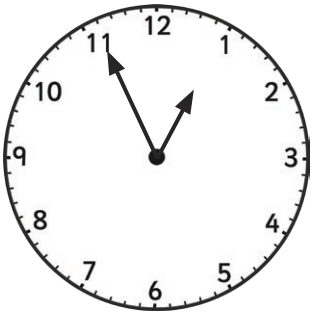

In the afternoon
12:56 p.m.
12:56

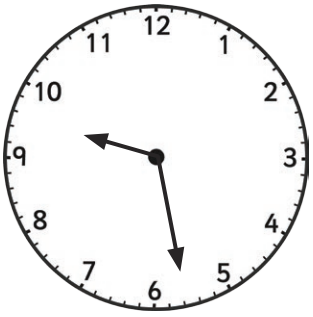

In the evening
9:28 p.m.
21:28

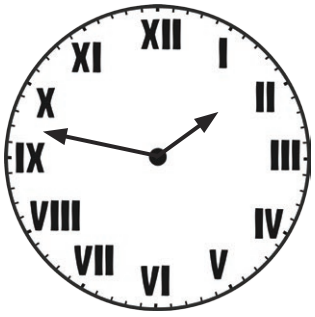

In the afternoon
1:47 p.m.
13:47

Read, Write and Compare the Time: Match Analogue to Digital Answers

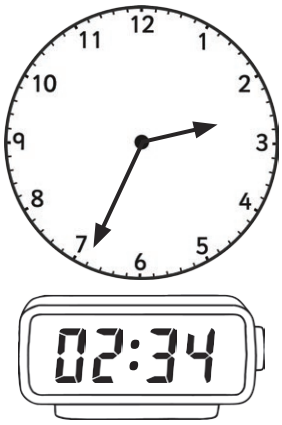

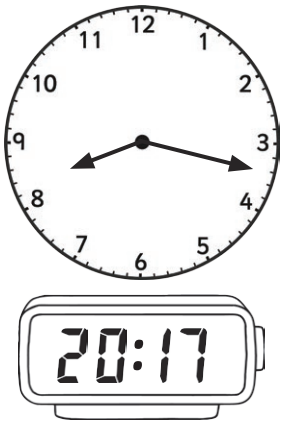

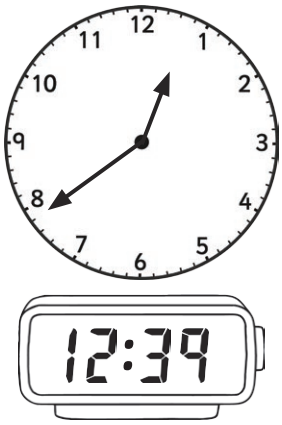

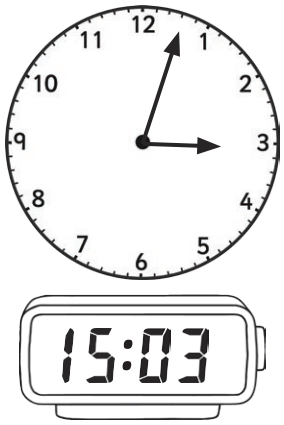

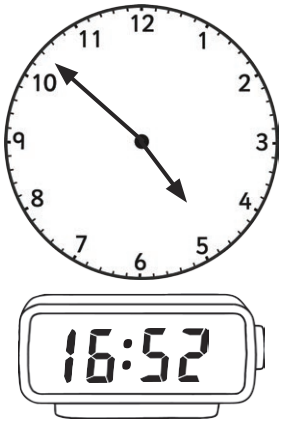

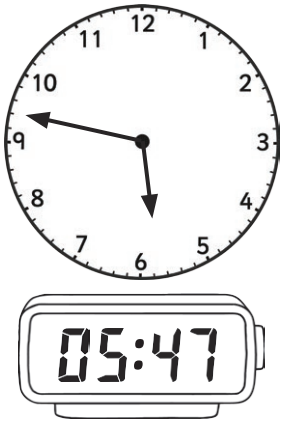

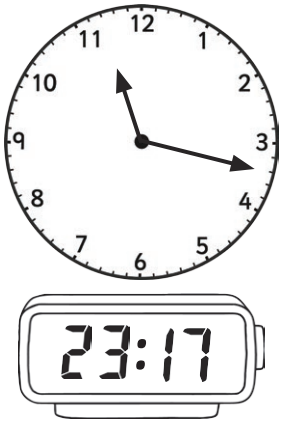

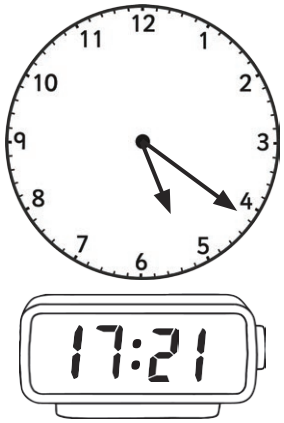

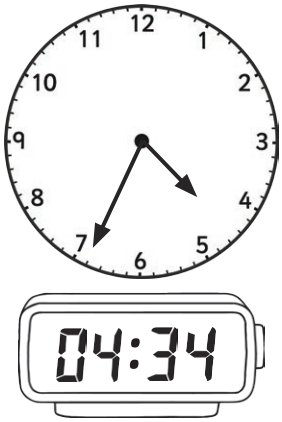

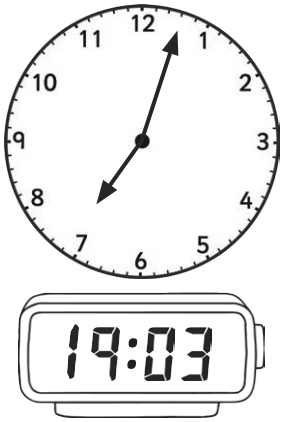

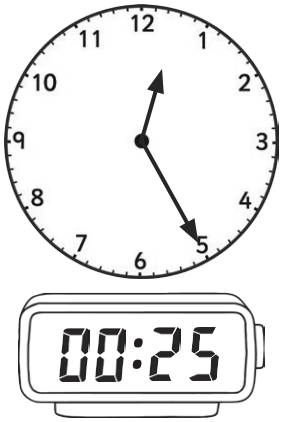

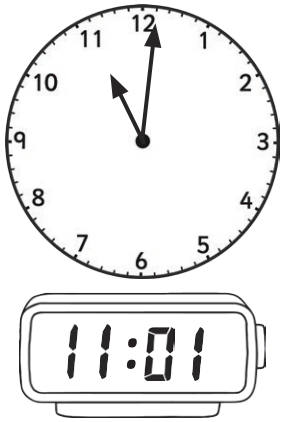

Draw the time on each clock to match the digital time.

Compare the Time: Which Is Earlier? Answers

For each pair of clocks, ring the earlier time.

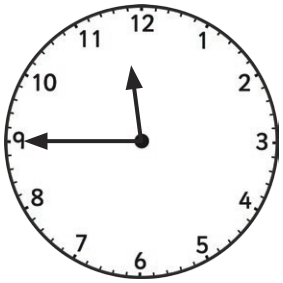

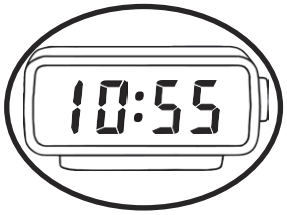

(morning)

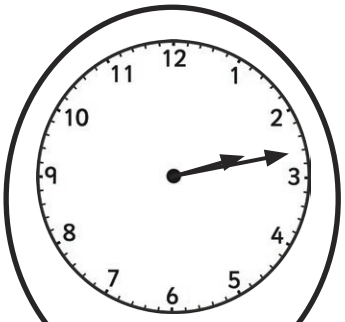

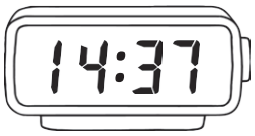

(afternoon)

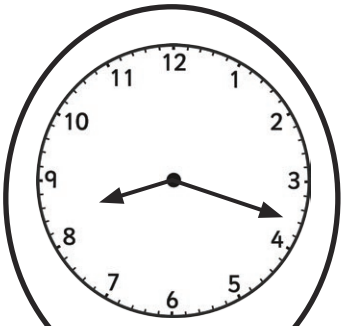

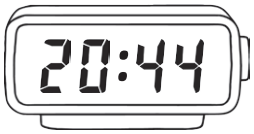

(evening)

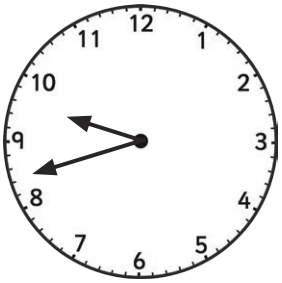

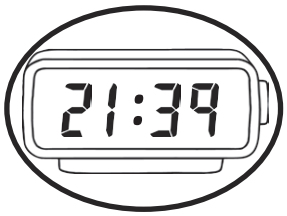

(evening)

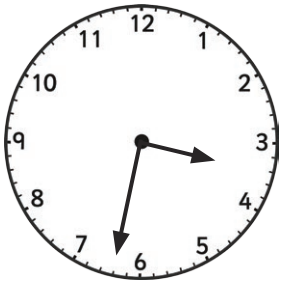

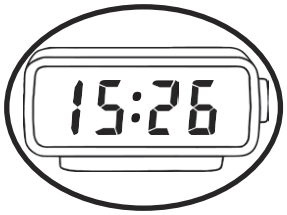

(afternoon)

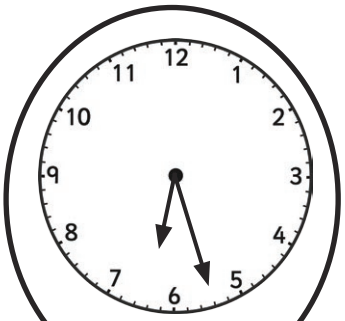

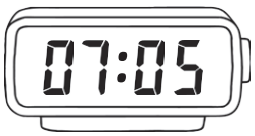

(morning)

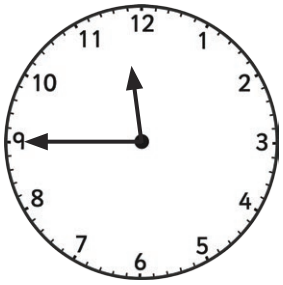

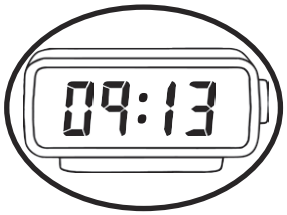

(morning)

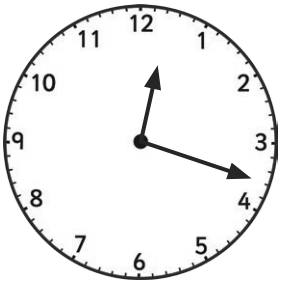

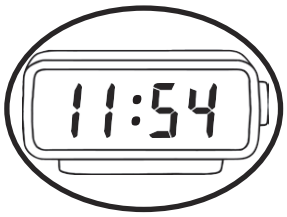

(afternoon)